Determine what the value of A means in each problem.

1)

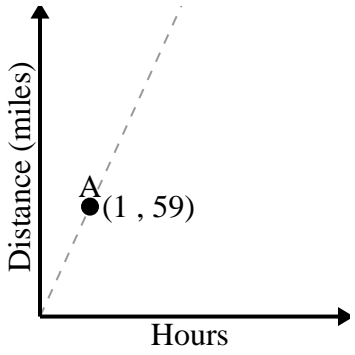

2)

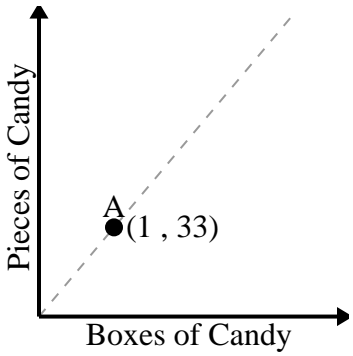

3)

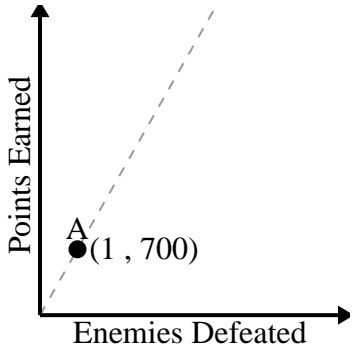

4)

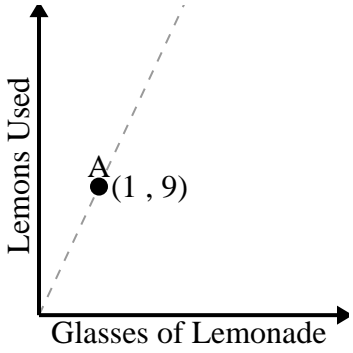

5)

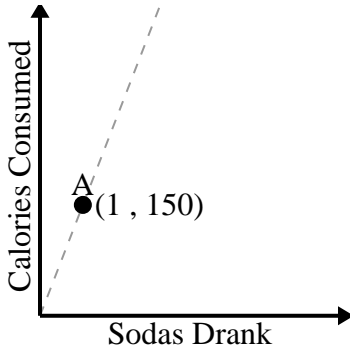

6)

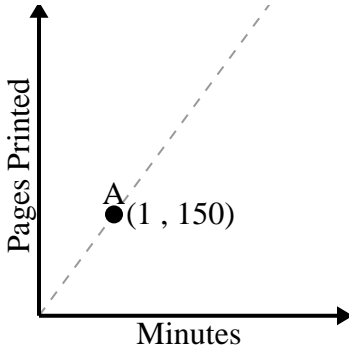

1-6	83	67	50	33	17	0

Determine what the value of A means in each problem.

1)

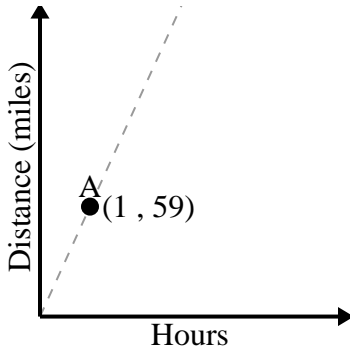

Every hour 59 miles are travelled.

2)

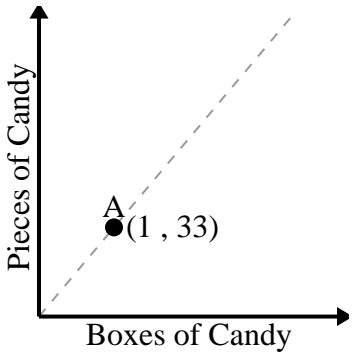

Every box of candy has 33 pieces of candy.

3)

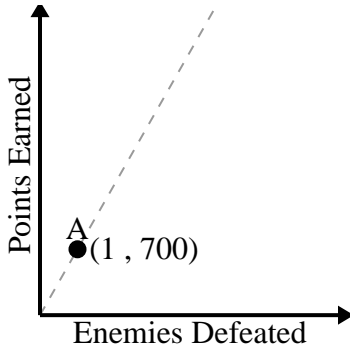

For every enemy defeated 700 points are earned.

4)

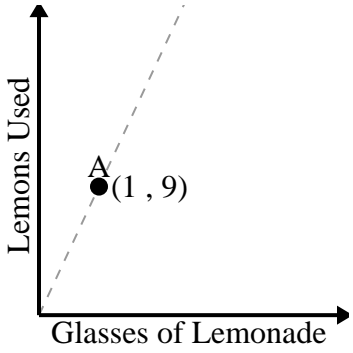

Every glass of lemonade requires 9 lemons.

5)

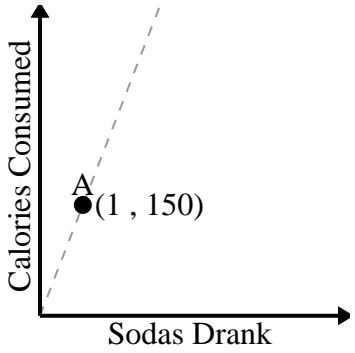

For every soda drank 150 calories are consumed.

6)

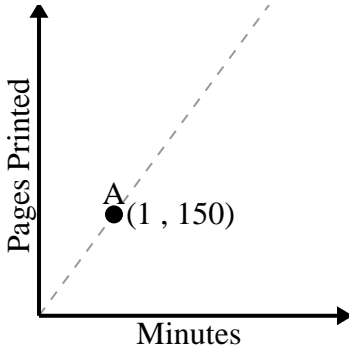

Every minute 150 pages are printed.

1-6	83	67	50	33	17	0